SECOND MID-TERM EXAMINATION - 2024

MATHS
(RAINBOW)

Max. Marks: 50

Std - LKG

Time: 2 Hr

Name of the Student:	Written	Oral	Total
Name of the School:			

I. Write the numbers from 11 to 15: 10 x 1 = 10

II. Tick ☑ the more and cross ☒ the less. 5 x 2 = 10

1.

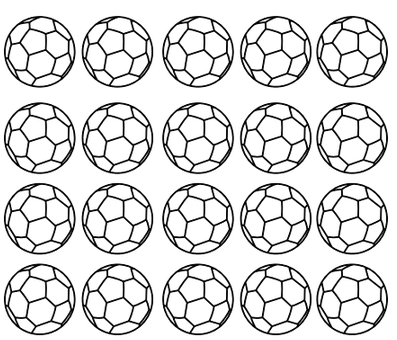

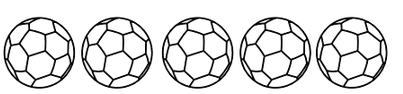

2.

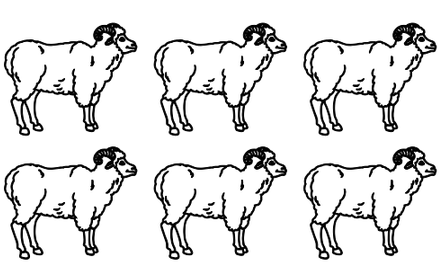

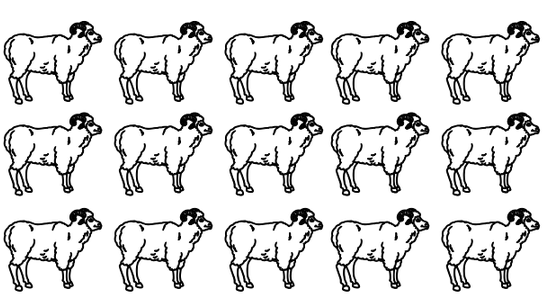

3. 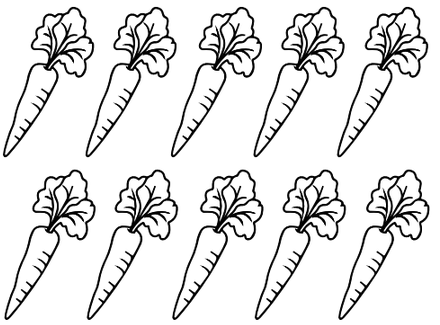 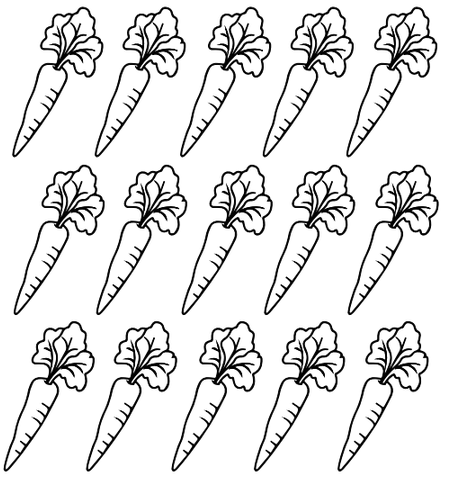

4. 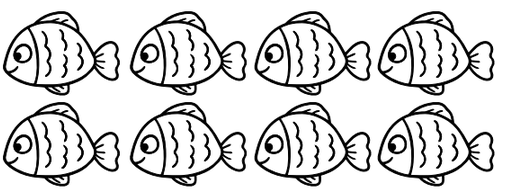 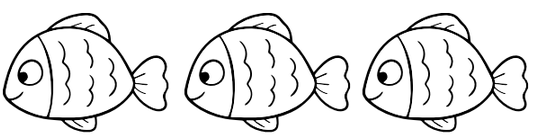

5. 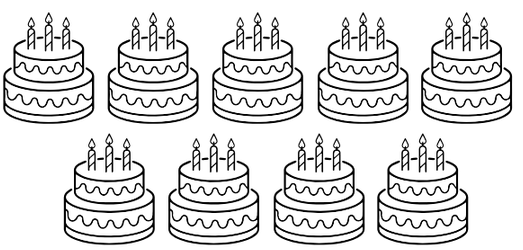 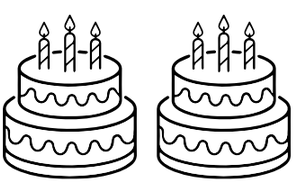

III. Count and write the numbers: 5 x 1 = 5

1. 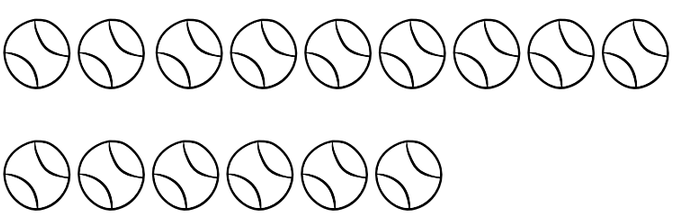

2. 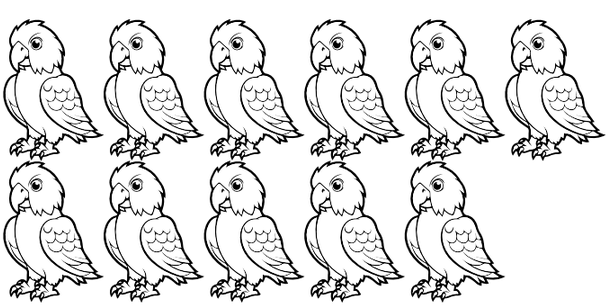

3. 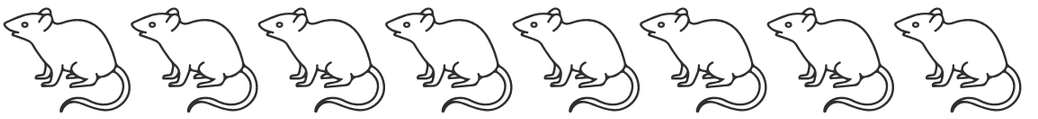

4. 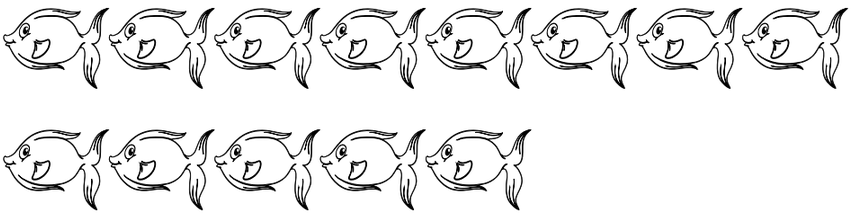

5. 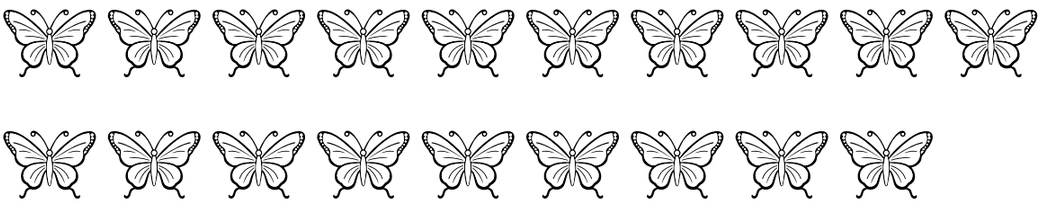

IV. Colour the shapes in each row that matches picture in the box: **5 x 1 = 5**

1. 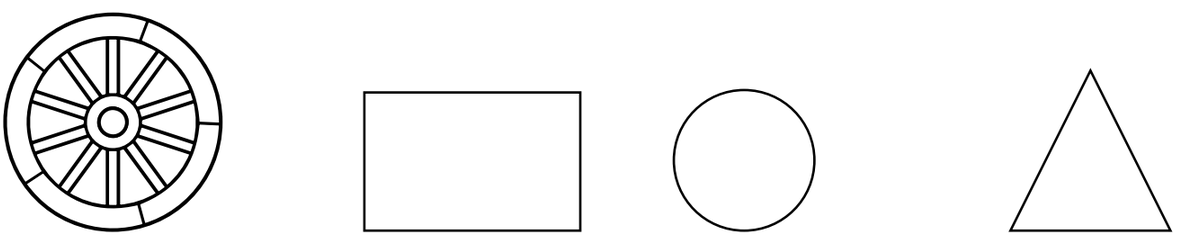

2. 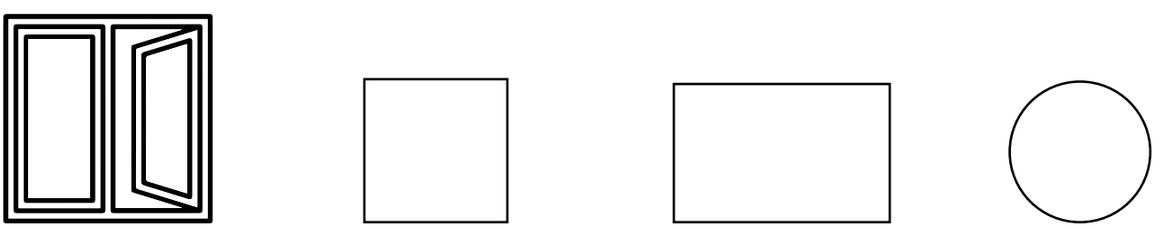

3. 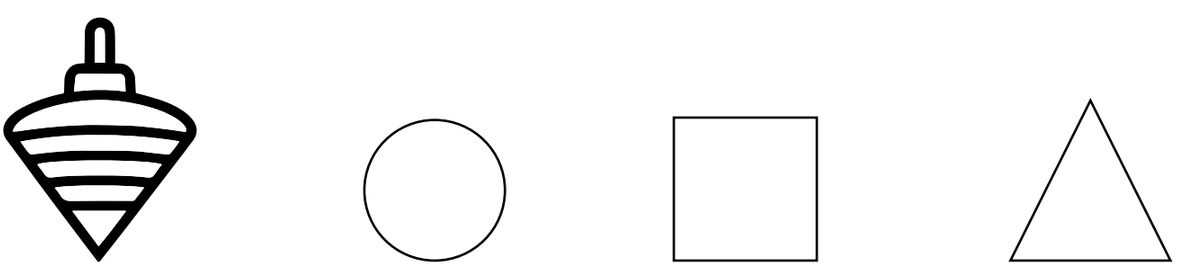

4. 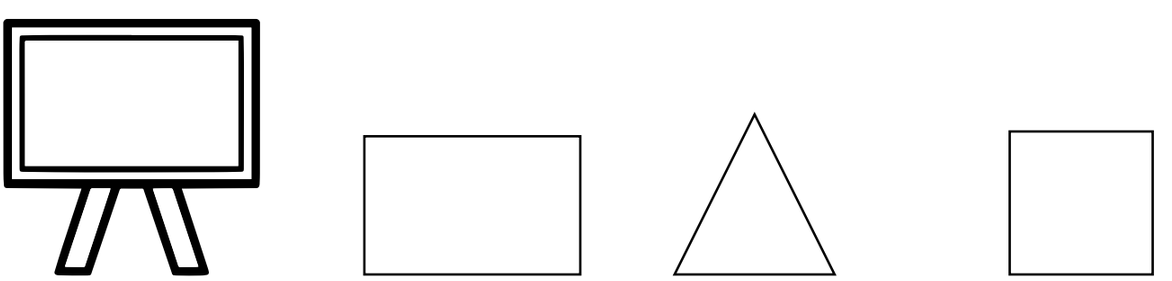

5. 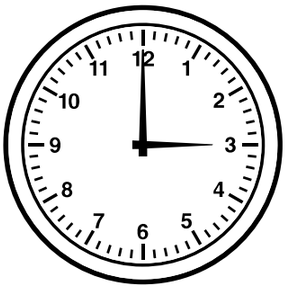

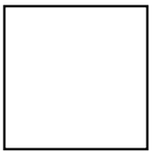
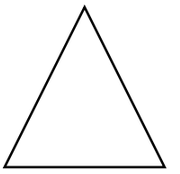
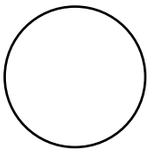

V. Oral: **20**

1. Show the fingers and say the numbers.

2. Say the numbers 11 to 20.

3. Identify the shapes.