QUARTERLY EXAMINATION - 2024 - 25

MATHS
(RAINBOW)

Max. Marks: 100

Std - UKG

Time: 2 Hrs

Name of the Student:	Written	Oral	Total
Name of the School:			

I. Write the numbers 1 to 50: 10

II.

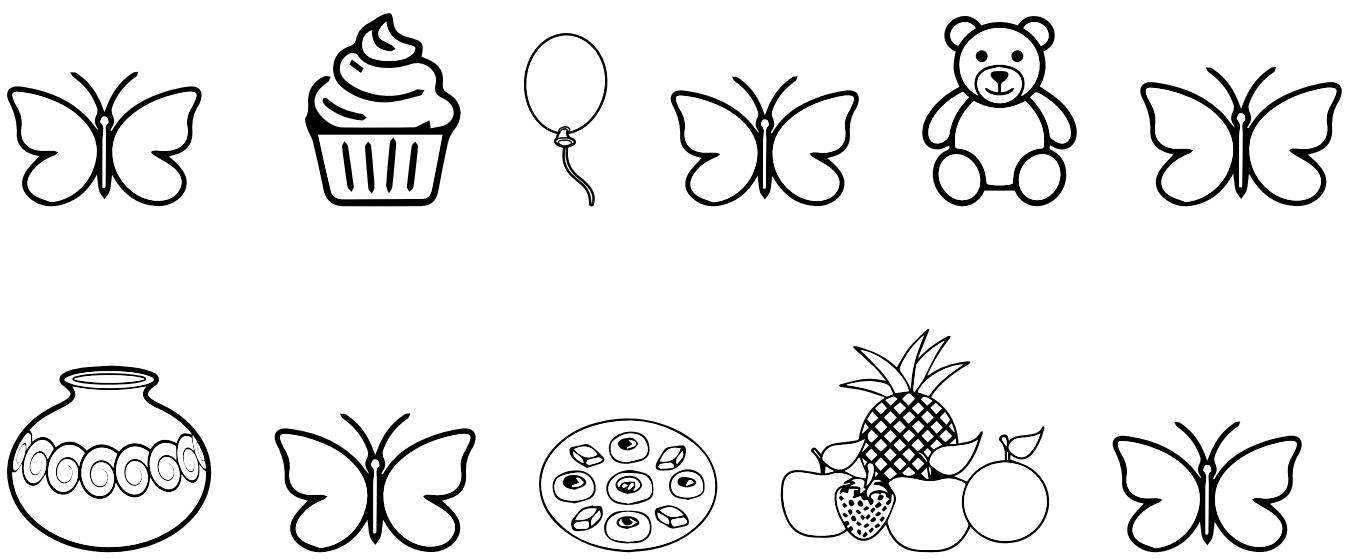

Circle the same objects: 5

III.

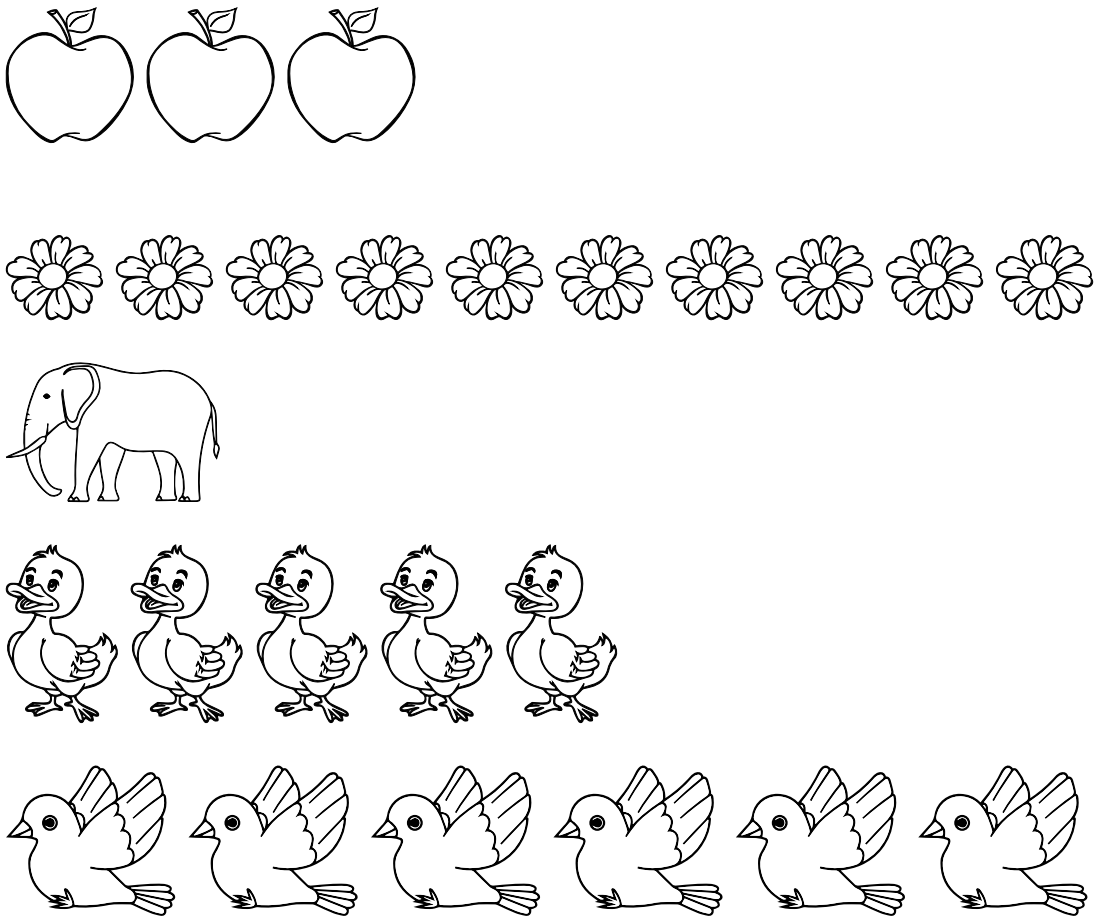

How many are there? Count and write: 5 x 2 = 10

IV.

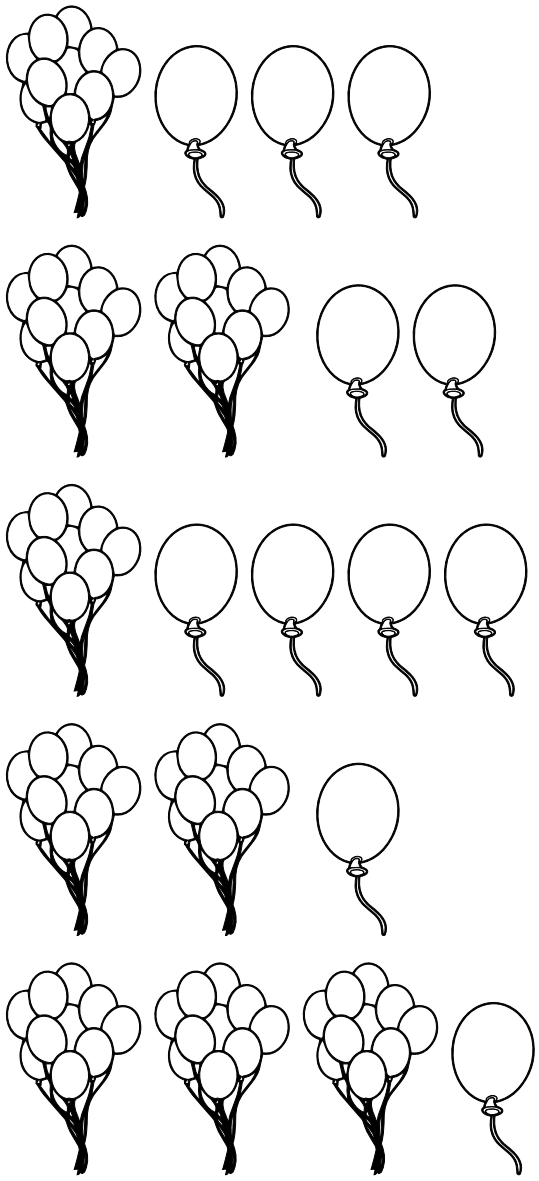

Count the balloons & write the numbers in the box: 5 x 1 = 5

Tens Ones

Tens Ones

Tens Ones

Tens Ones

Tens Ones

V.

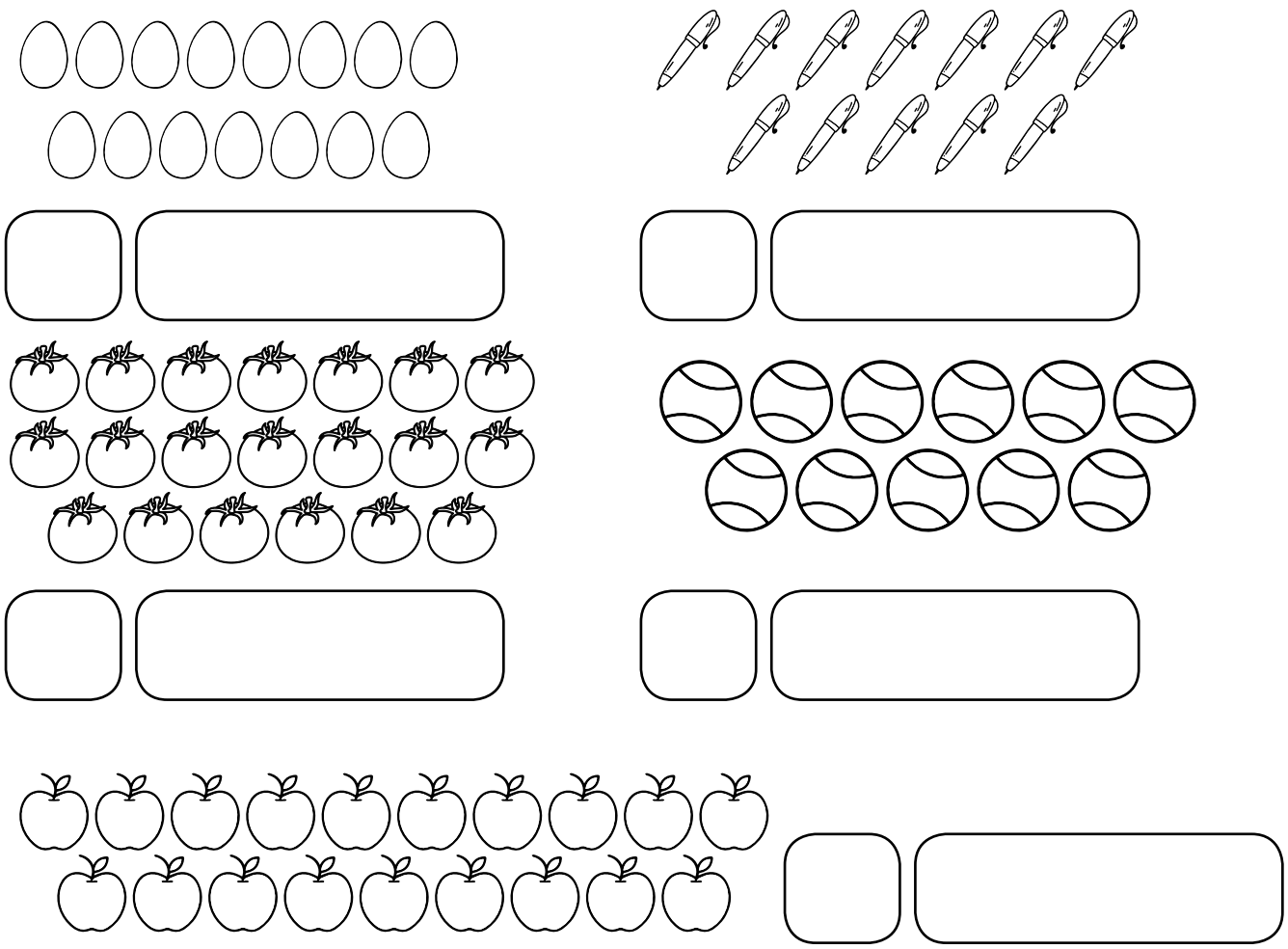

Count and write the numbers andthe numbers name:

5 x 2 = 10

VI.

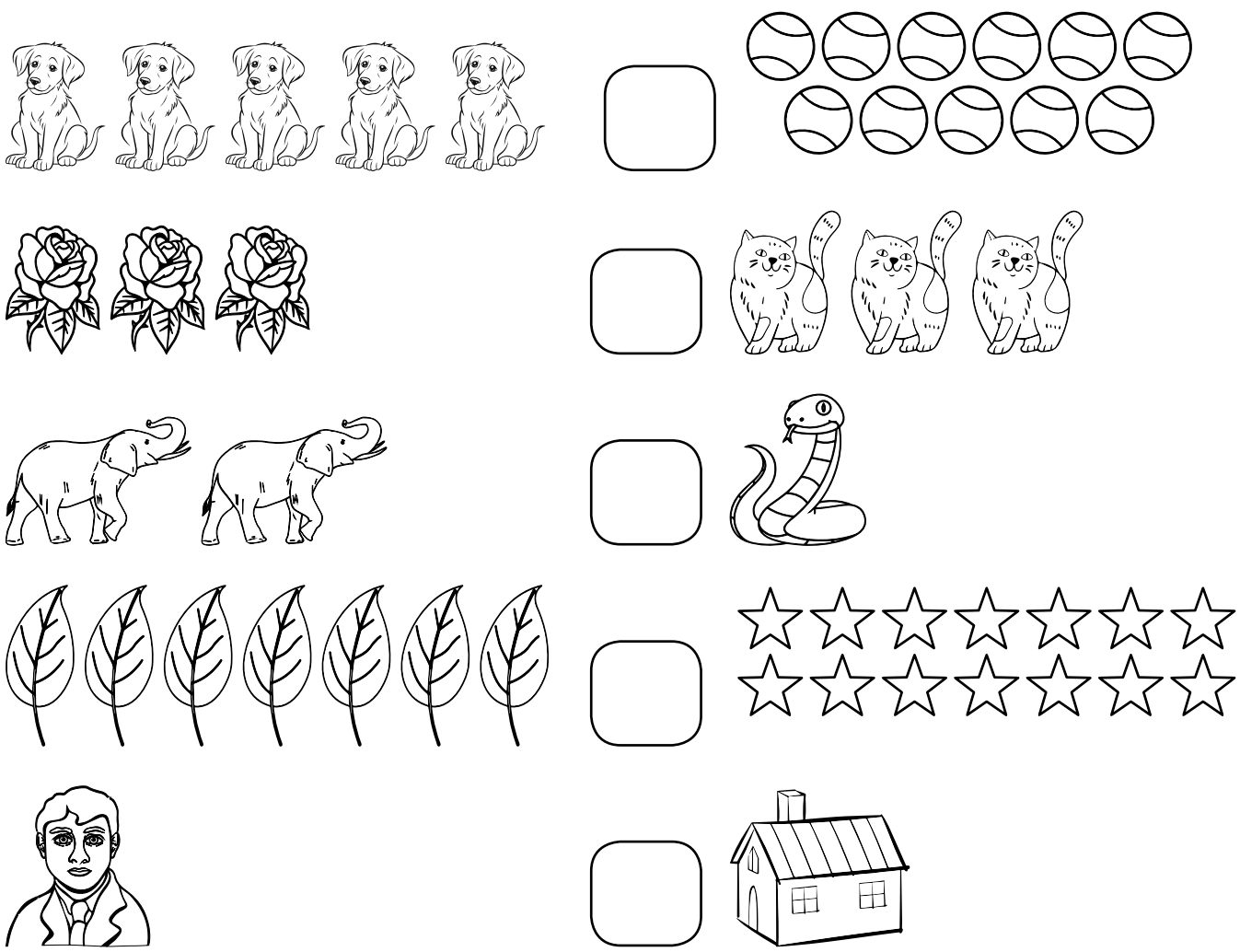

Count and compare greater than [>] less than [<] equal to [=] symbols: 10

VII.

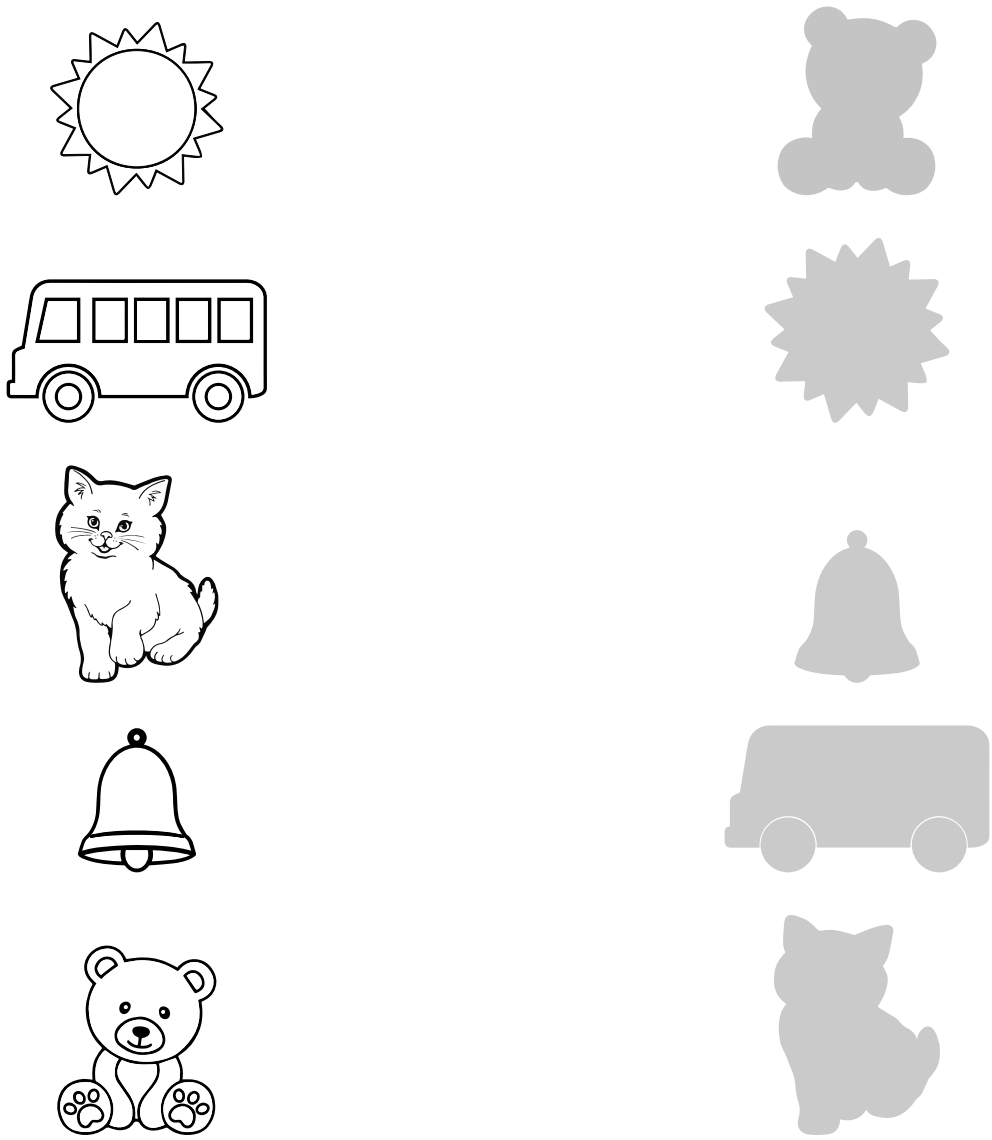

Draw a lines to join the picture with the correct shapes: 5

VIII.

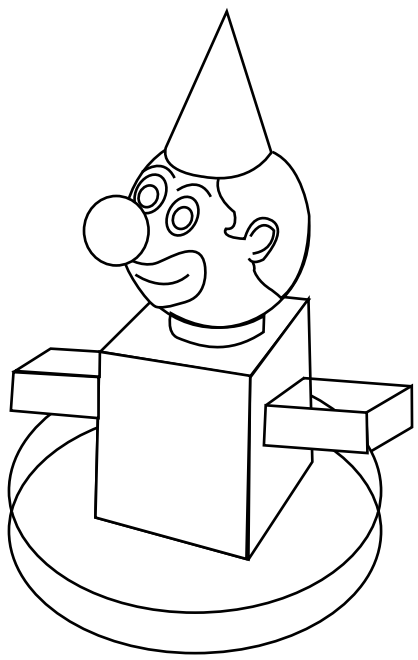

Colour the shapes given picture: 5

IX. Oral: 40

1. Tell the numbers 1 to 100.
2. Spell the numbers name 11 to 20.
3. Identify biggest, smallest, taller, shorter, longer, shorter.