SUMMATIVE ASSESSMENT – FIRST TERM

MATHEMATICS

Max. Marks: 60

Std - LKG

Time: 2 Hrs

Name of the School:	**Name of the Student:**
Place:	**Roll No.:**

I. Write numbers 1 to 5: 10 marks

II.

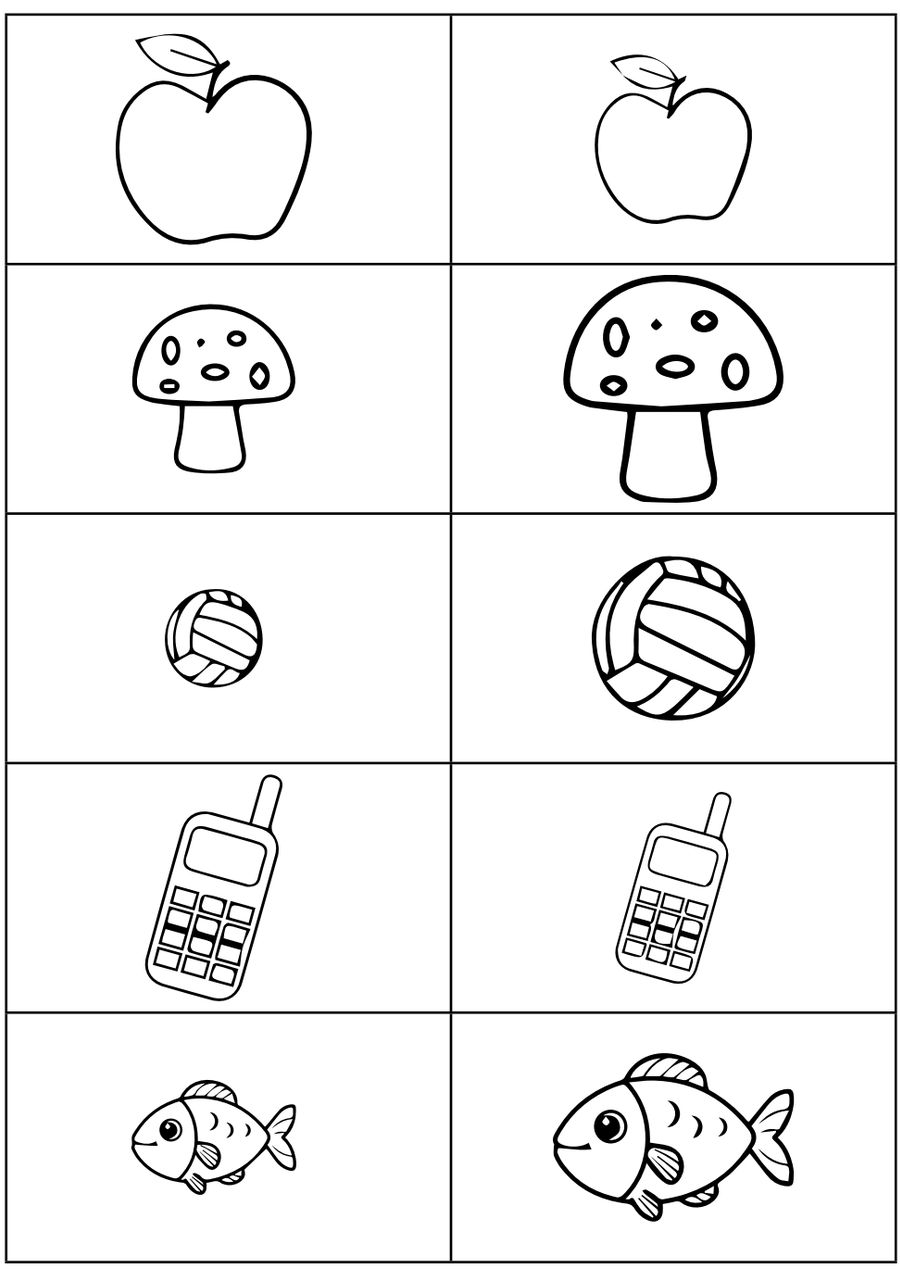

Colour only the small objects (10 Marks)

III. Count and match — 10 marks

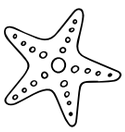	5
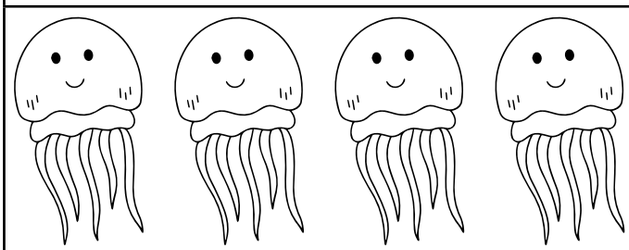	2
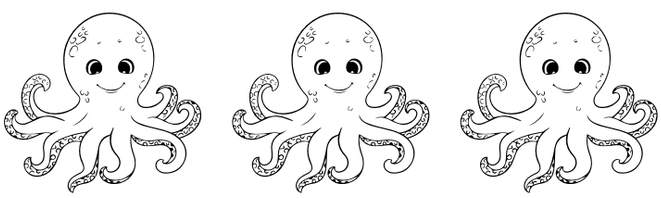	4
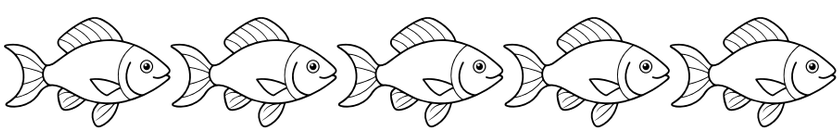	1
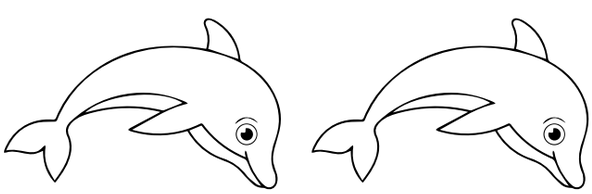	3

IV.

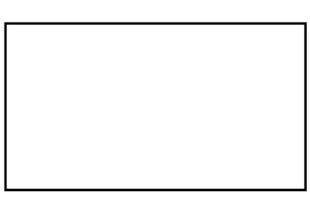

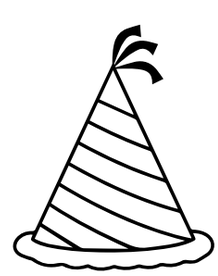

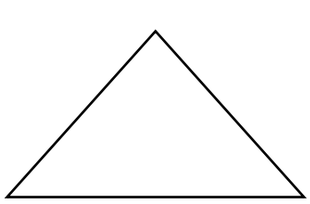

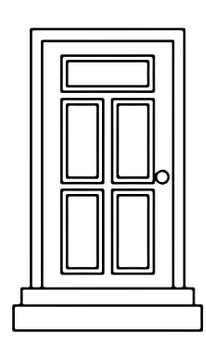

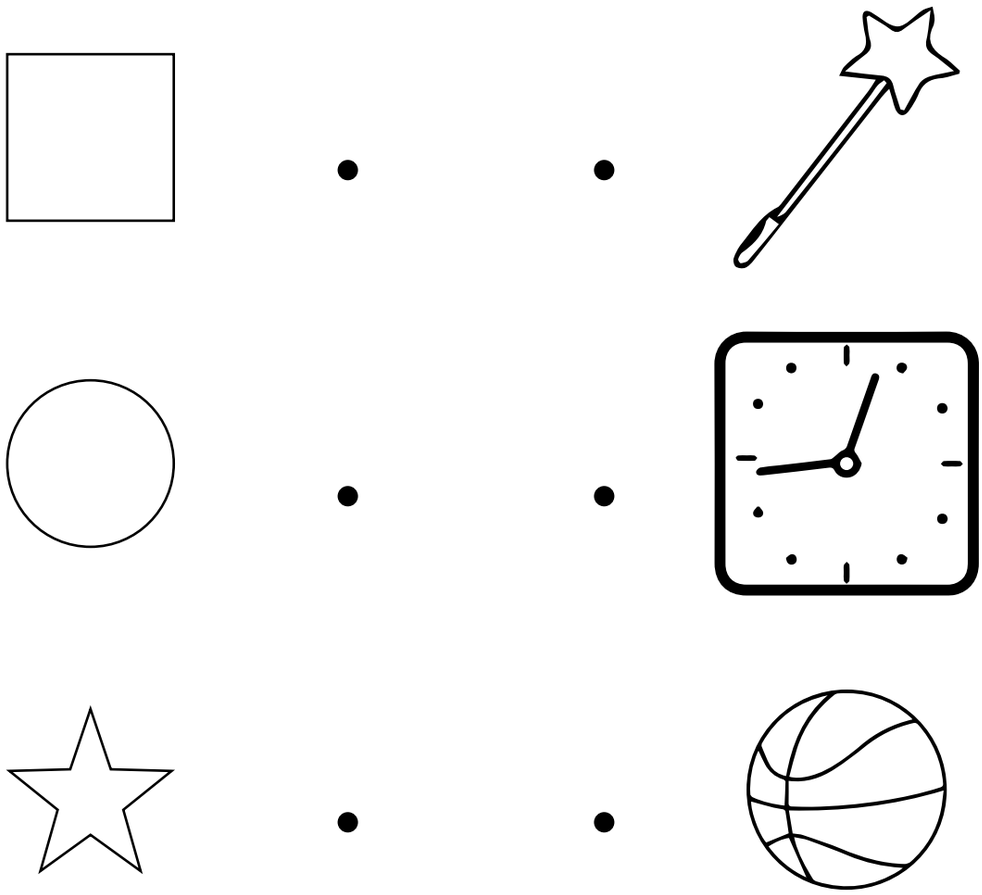

Match the shapes — 10 marks

V.

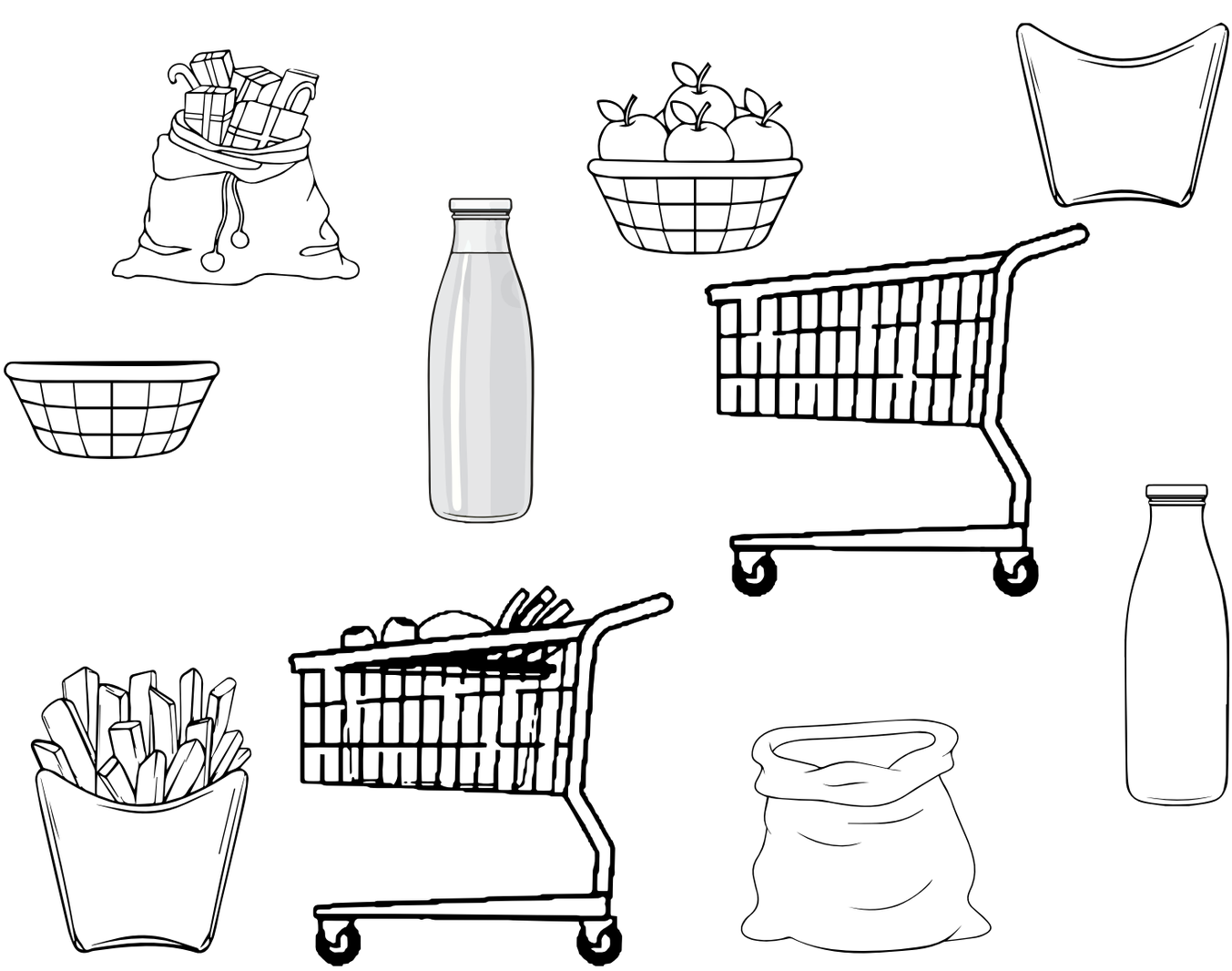

Circle all the empty objects: **10 marks**

VI. Count and circle (10 marks)

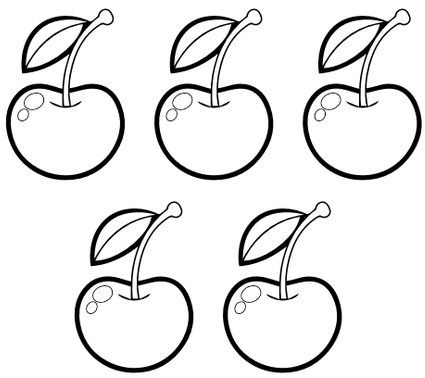

1 4 5

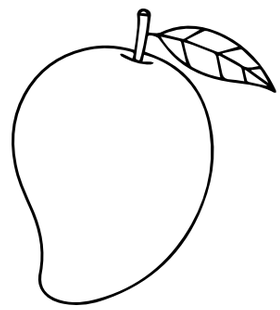

1 2 3

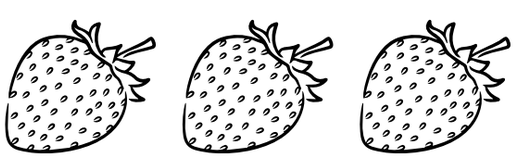

4 3 1

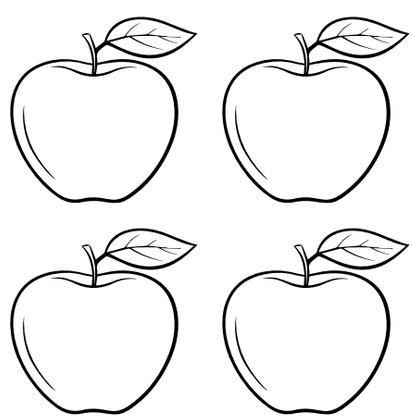

5 4 2

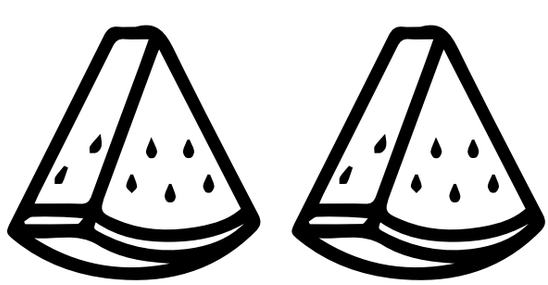

1 2 3