SECOND MID-TERM EXAMINATION - 2023

MATHS
(RAINBOW)

Max. Marks: 50

Std - LKG

Time: 2 Hr

Name of the Student:	Written	Oral	Total
Name of the School:			

I. Write the numbers from 11 to 15: 5 x 2 = 10

II. Count & write the numbers: 5 x 1 = 5

1. 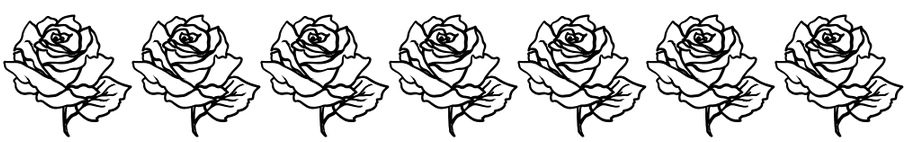

2. 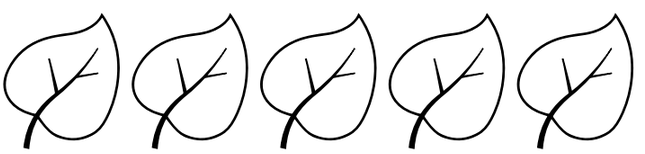

3. 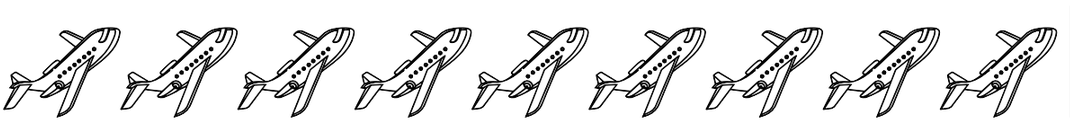

4. 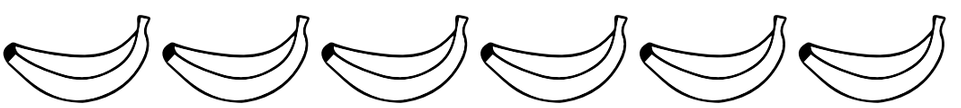

5. 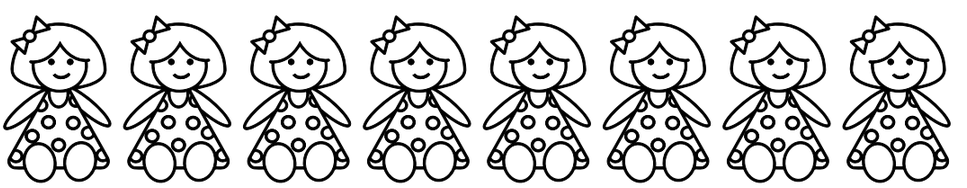

III.

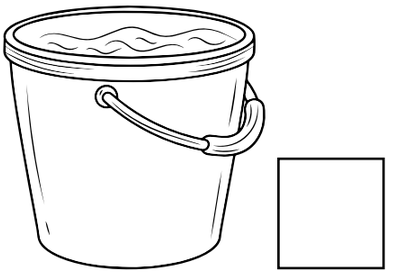

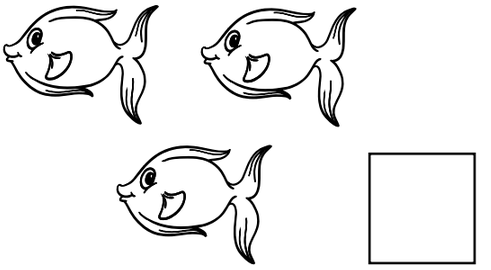

a) Tick (✓) the more and cross (×) the less: **4 x 1¼ = 5**

b)

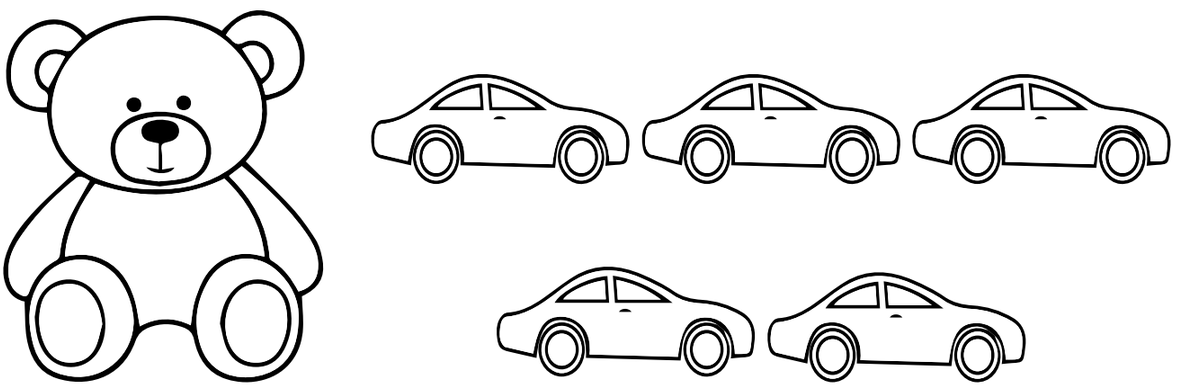

Colour one doll pink, colour a few cars blue:

IV. Match the following: **5 x 1 = 5**

1. 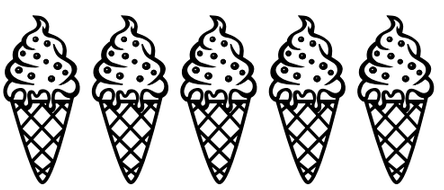 - 3

2. 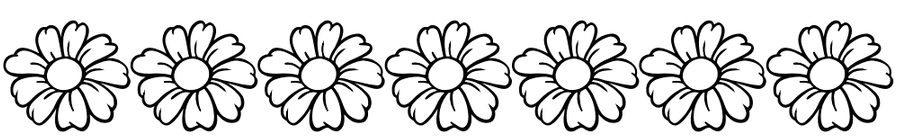 - 5

3. 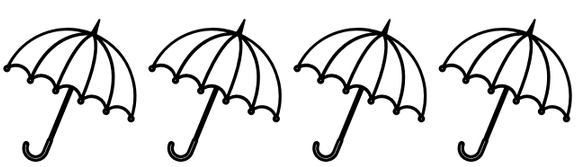 - 6

4. 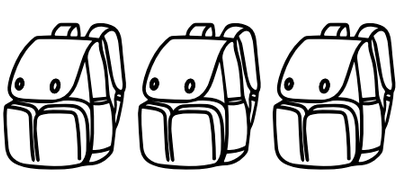 - 7

5. 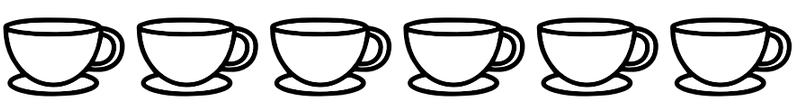 - 4

V. Draw the following shapes.: **2 x 2½ = 5**

1. Circle

2. Triangle

VI. Oral: **2 x 10 = 20**

1. Tell the numbers from 1 to 50.

2. Tell the shapes name.