THIRD MID TERM EXAMINATION

EVS
(RAINBOW)

Max. Marks: 50

Std - LKG

Time: 2 Hrs

Name of the Student: _____ Name of the School: _____	Written	Oral	Total

I.

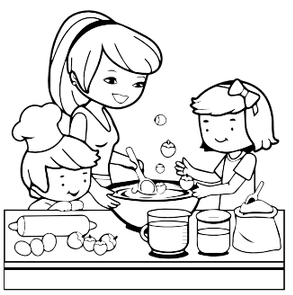

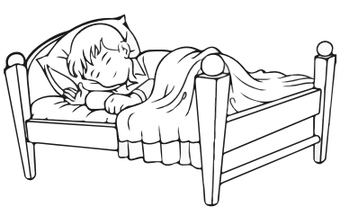

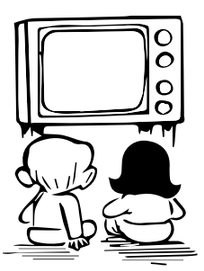

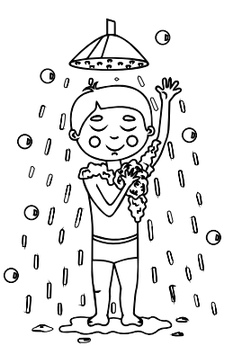

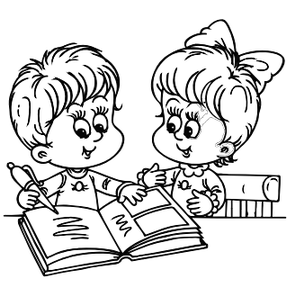

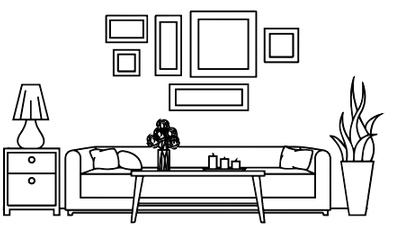

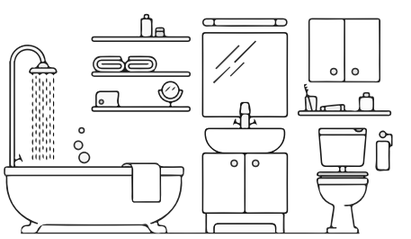

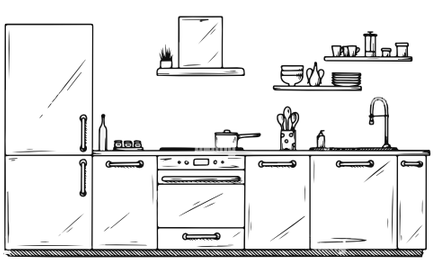

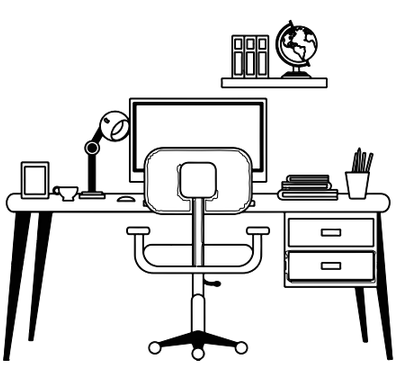

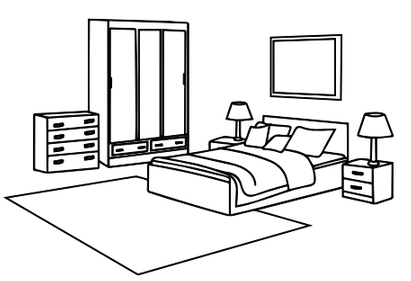

Match the following: 5 x 2 = 10

II.

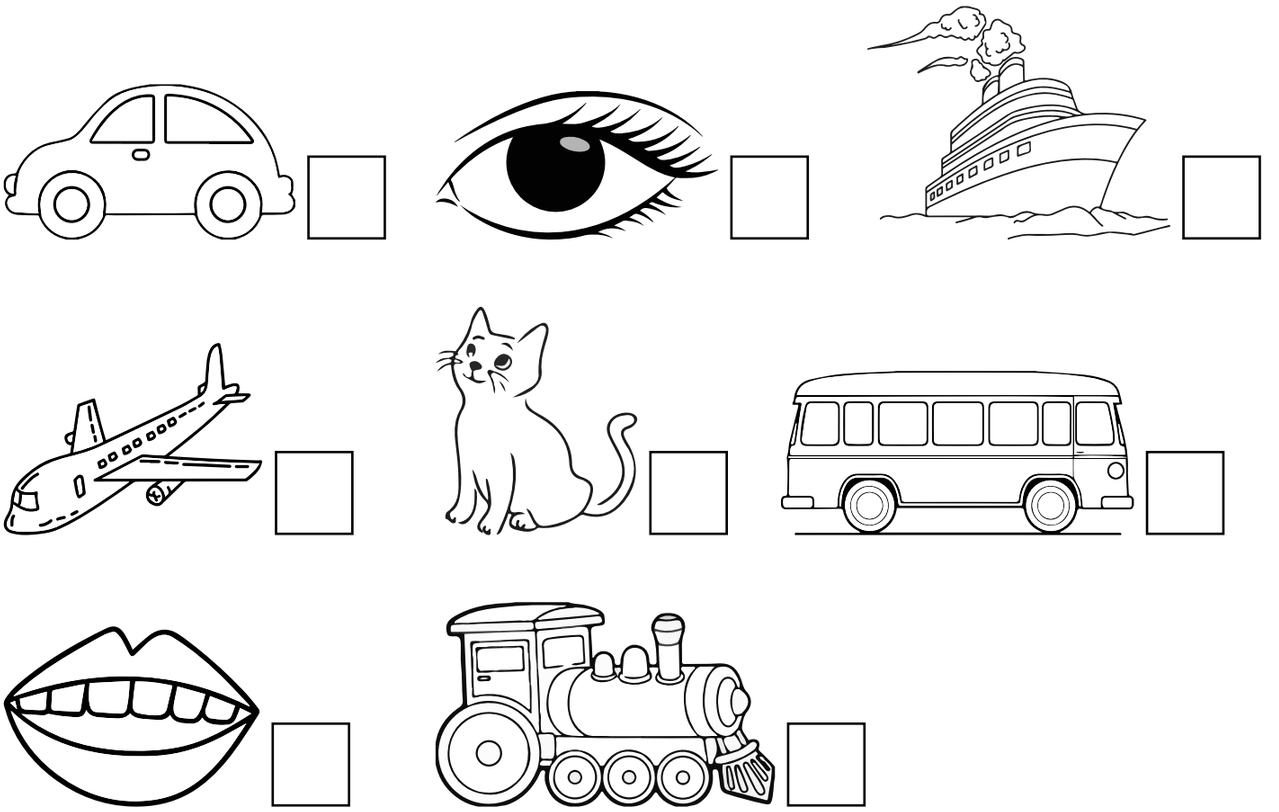

Tick (✓) the transport only 5 x 2 = 10

III.

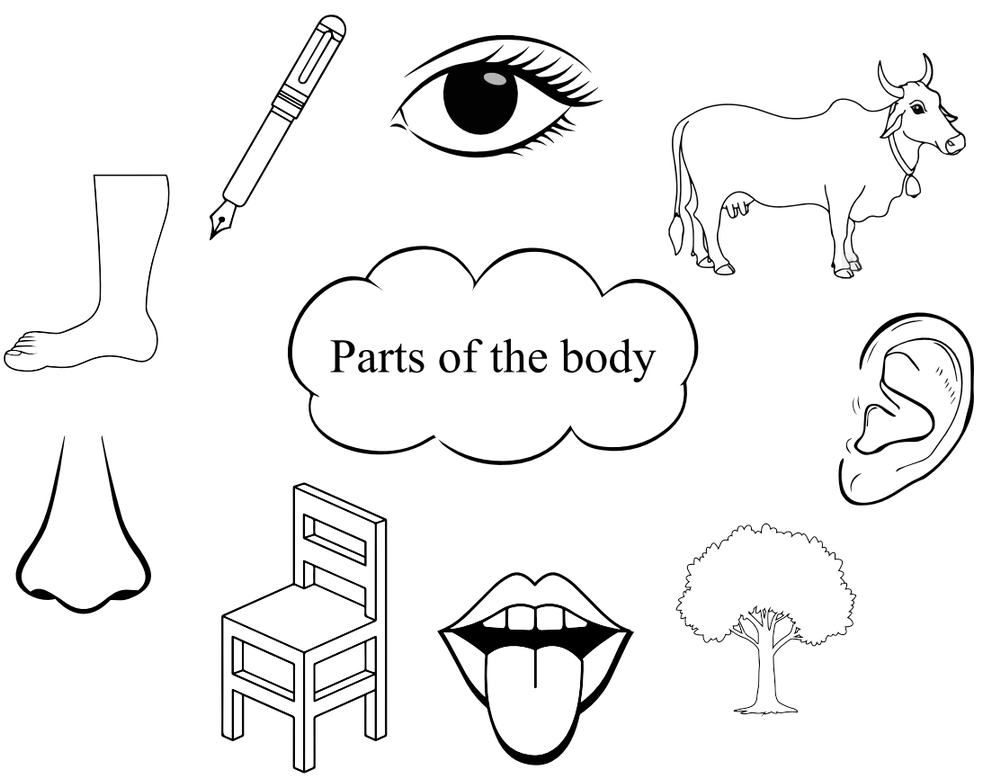

Draw lines from the correct pictures to match the centre: 5 x 2 = 10

IV. Oral: 2 x 10 = 20

1. Name any 5 transport.
2. Name any 5 people who help us.