QUARTERLY EXAMINATION - 2023

U.K.G **MATHS** Time : 2 Hrs Marks : 100

Name :	Written	Oral	Total
Class : U.K.G Sec :			
Sub : MATHS (Rainbow)			

I. Write the numbers from 1 to 50: 10

II. Write the number names from 1 to 10: 10

1		6	
2		7	
3		8	
4		9	
5		10	

III. Match the number names with the numbers: 5

11 - nineteen

13 - eleven

15 - seventeen

17 - thirteen

19 - fifteen

IV.

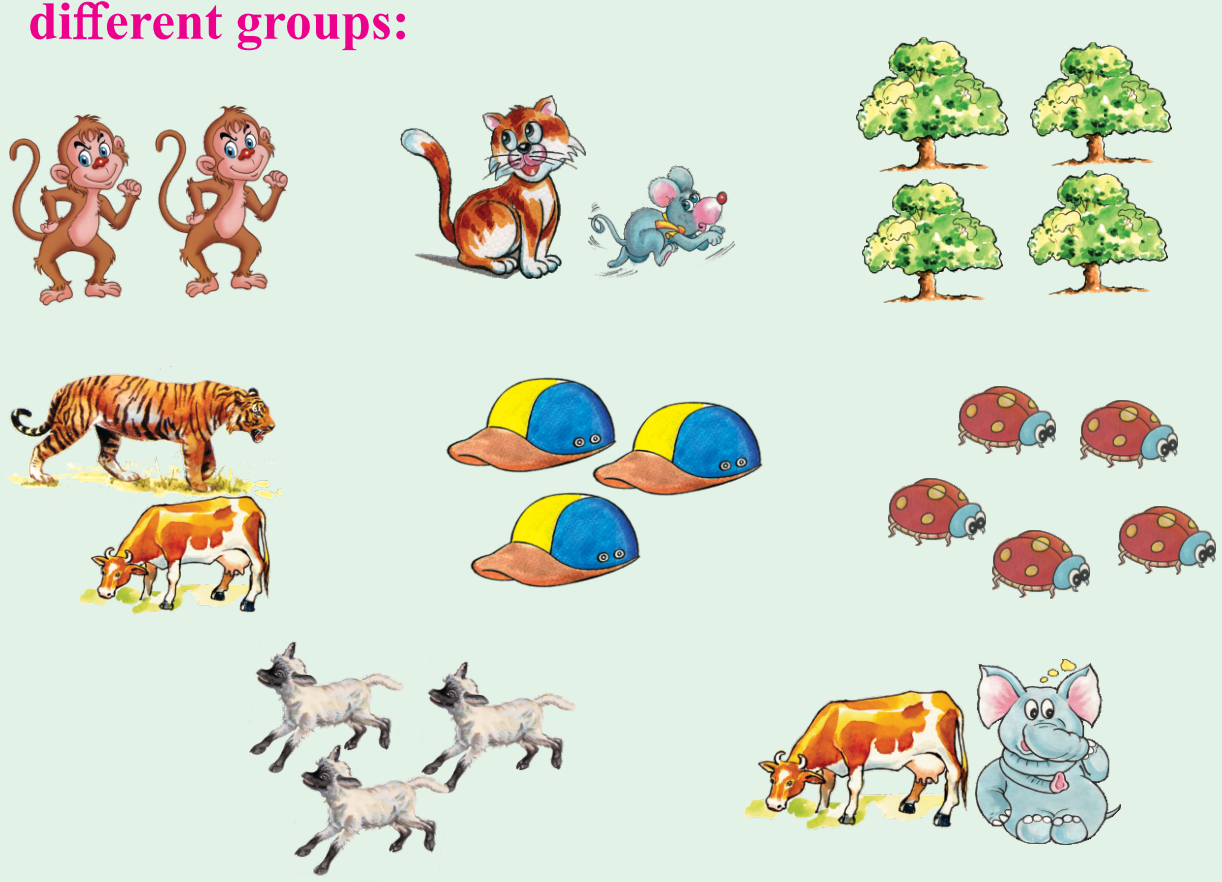

Circle the same objects and form them into different groups: 5

V. Fill in the blanks: 10

Before		After		Between		
	6	8		7		9
	13	16		11		13
	27	21		19		21
	14	27		26		28
	20	19		3		5

VI. Count and write the numbers: 5

1. 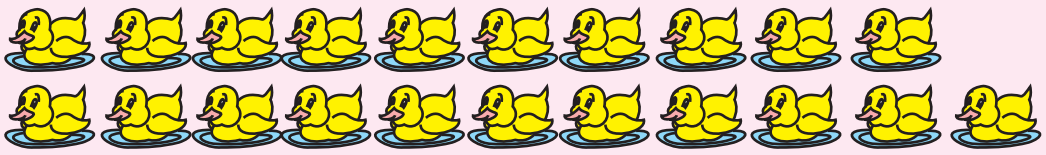 ☐

2. 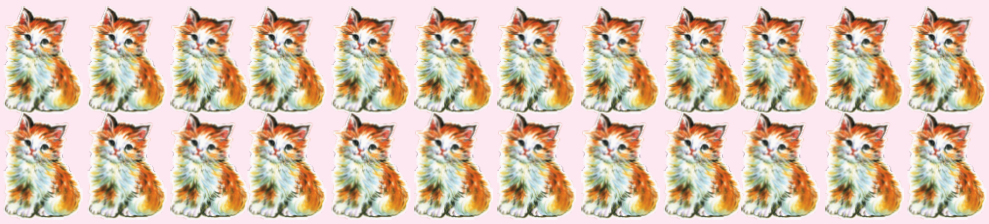 ☐

3. 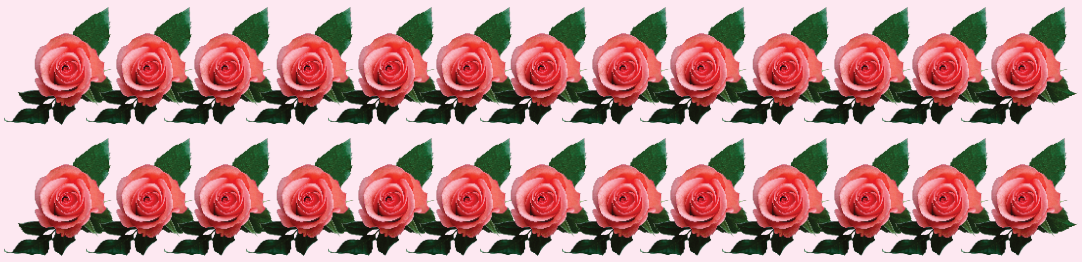 ☐

4. 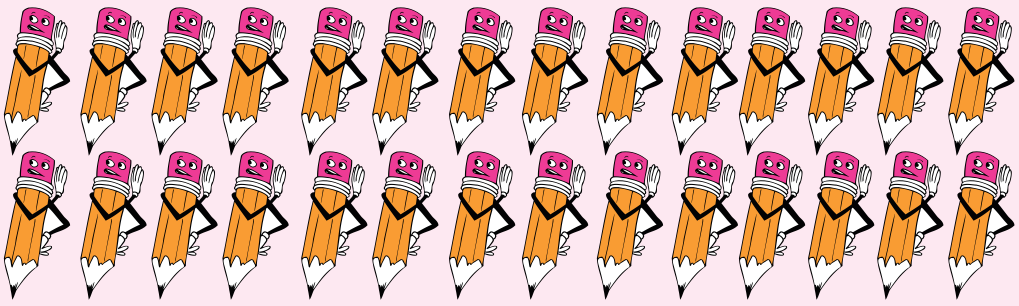 ☐

5. 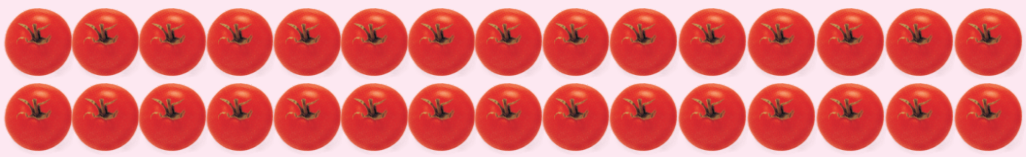 ☐

VII. Count the balloons and write the number in the box: 5

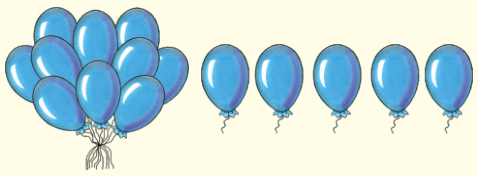 ☐ tens and ☐ ones

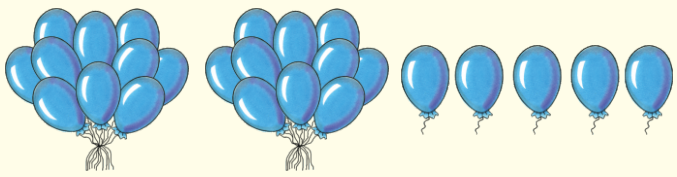 ☐ tens and ☐ ones

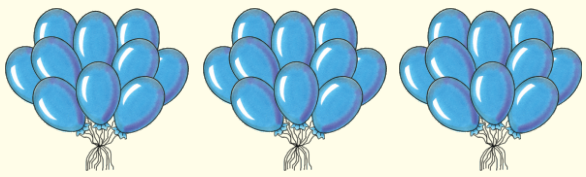 ☐ tens and ☐ ones

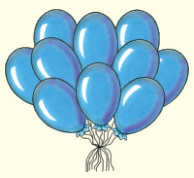 ☐ tens and ☐ ones

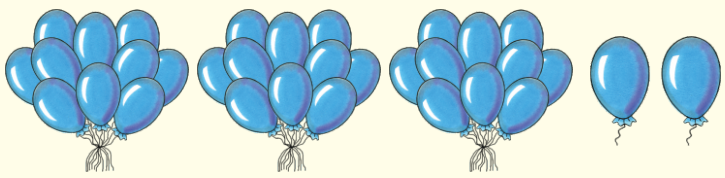 ☐ tens and ☐ ones

VIII.

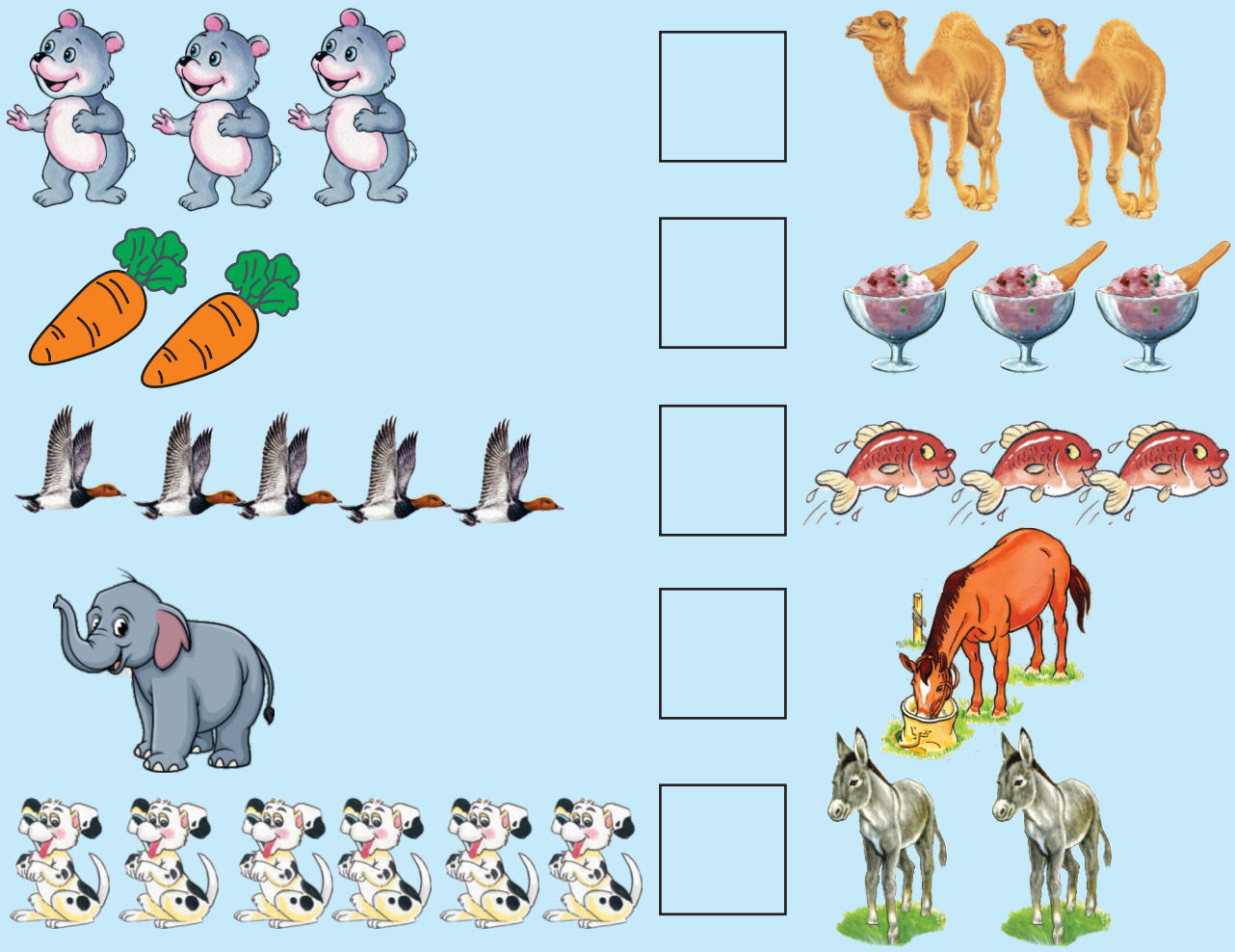

Write Greater than (>) Less than (<) equal (=): 5

IX.

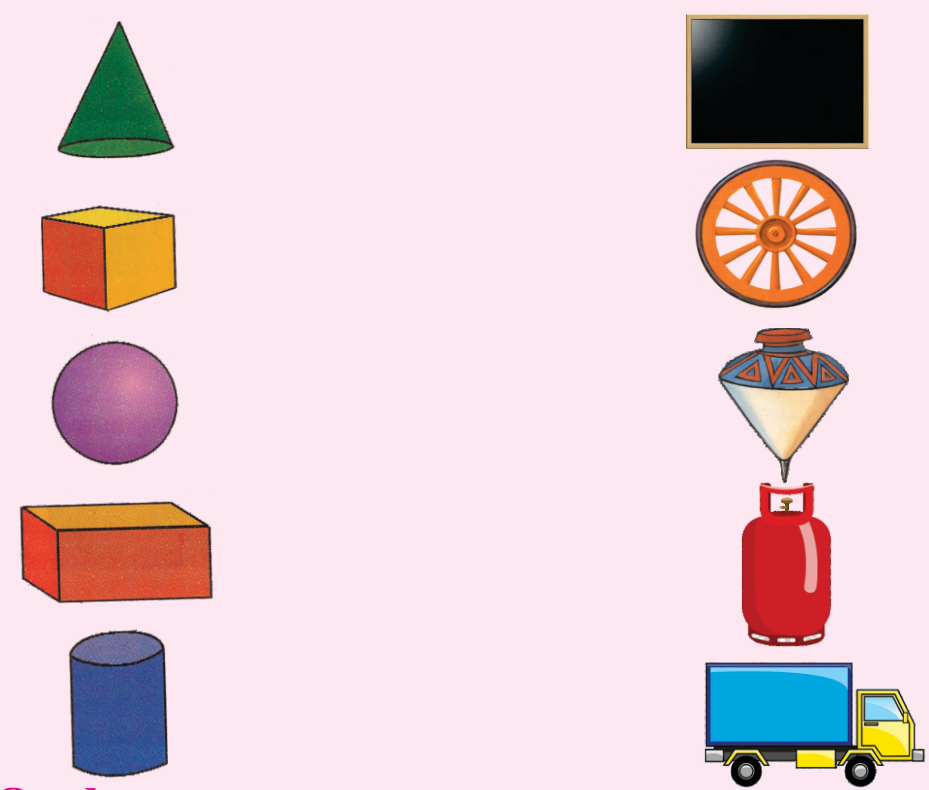

Match the shapes: 5

X. Oral: 40

1. Tell the shapes name.
2. Numbers from 1 to 50
3. Tell more or less, smaller, bigger, biggest, smallest, taller, shorter, longer